NAME _____ DATE _____

COMPOSITE SHAPES & FRACTION CONCEPTS

Interpret shares in composite shapes as halves, thirds and fourths.

1)

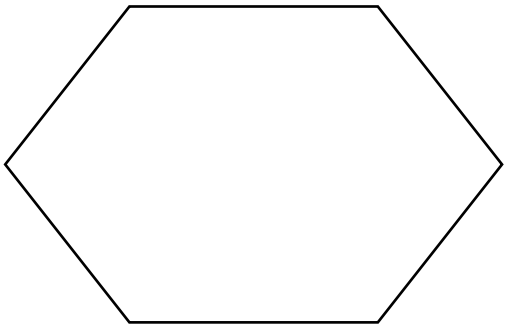

Name the pattern block used to cover 1 third of the hexagon. _____.

Sketch the 3 pattern blocks used to cover thirds of the hexagon.

Answer:

2)

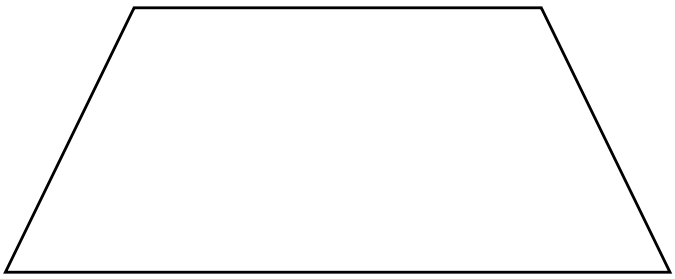

Name the pattern block used to cover 1 third of the trapezoid. _____.

Sketch the 3 pattern blocks used to cover thirds of the trapezoid.

Answer:

3)

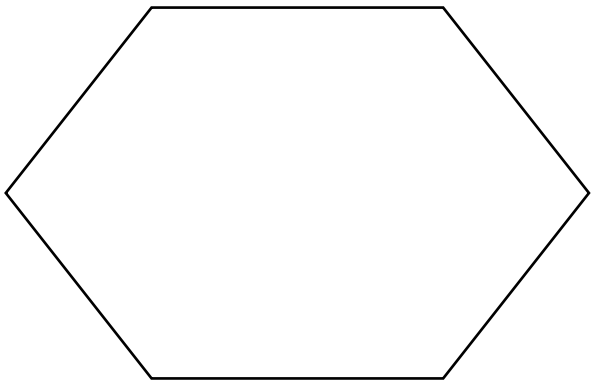

Name the pattern block used to cover 1 sixth of the hexagon _____.

Sketch the 6 pattern blocks used to cover sixths of the hexagon.

Answer:

edubuzzkids.com © 2015. All Rights Reserved.